Worksheet - Angles in Parallel Lines

Angles like these	Angles like these	Angles like these
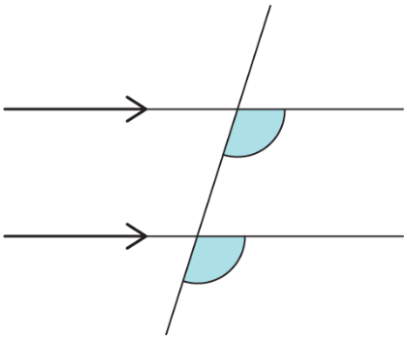	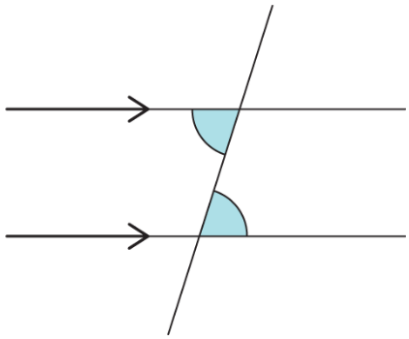	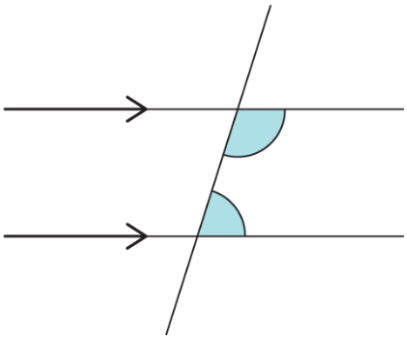
are called **corresponding angles**. Corresponding angles are equal.	are called **alternate angles**. Alternate angles are equal.	are called **allied angles** or co-interior angles. Allied angles add up to 180°.

1

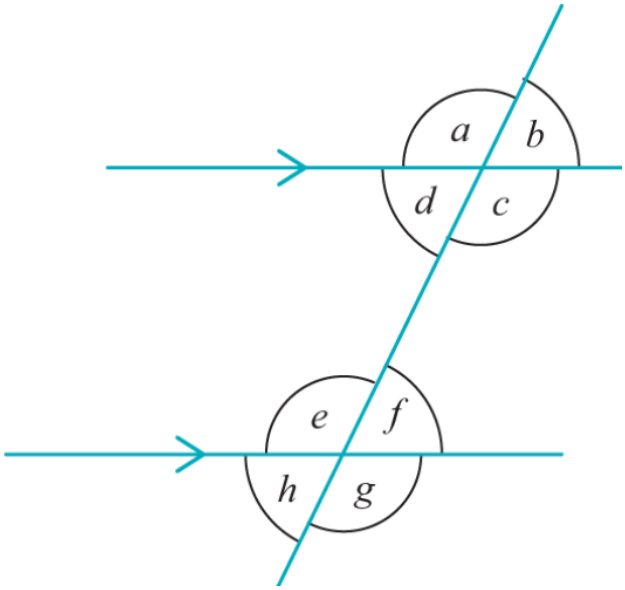

Copy and complete these statements to make them true.

a. Angles h and … are corresponding angles.
b. Angles d and … are alternate angles.
c. Angles e and … are allied angles.
d. Angles b and … are corresponding angles.
e. Angles c and … are allied angles.
f. Angles c and … are alternate angles.

2 State the sizes of the lettered angles in each diagram and give a reason.

a.

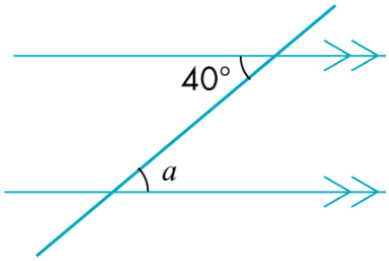

b.

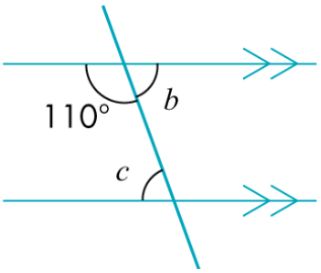

c.

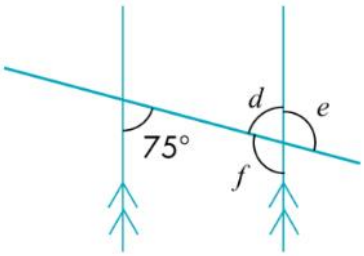

d.

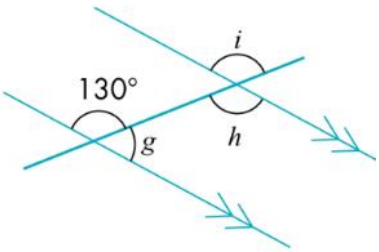

e.

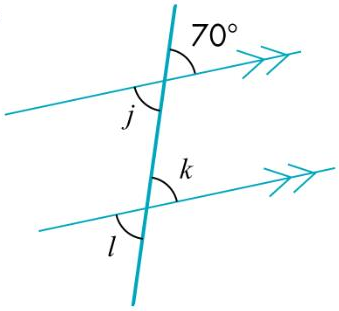

g.

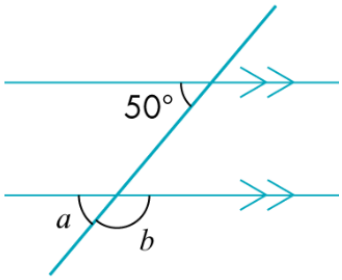

i.

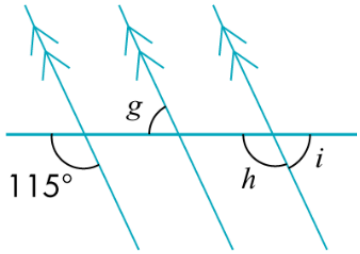

f.

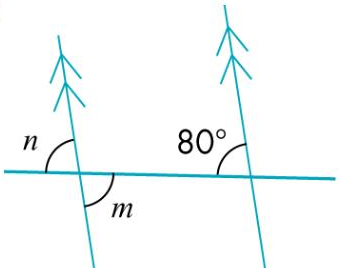

h.

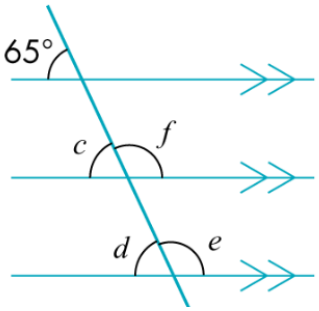

j.

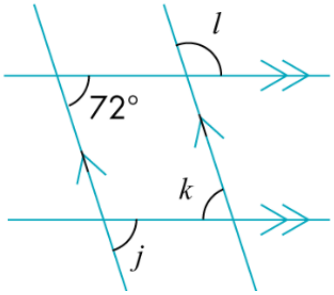

3 State the sizes of the lettered angles in these diagrams.

a.

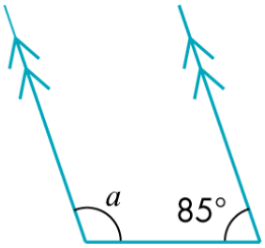

b.

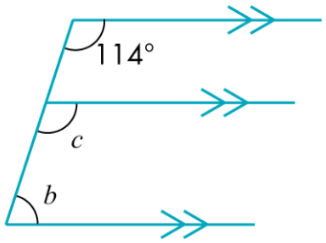